Name : _____ Score : _____

Reading Graduated Cylinder

Write the reading shown by each graduated cylinder.

1) 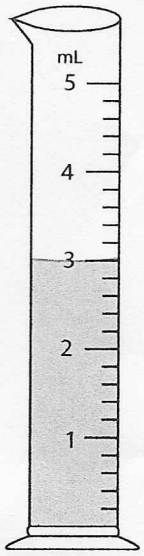

_____mL

2) 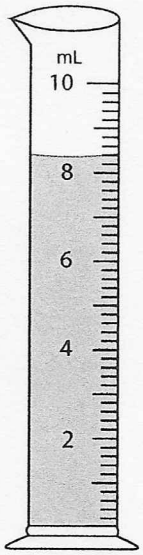

_____mL

3) 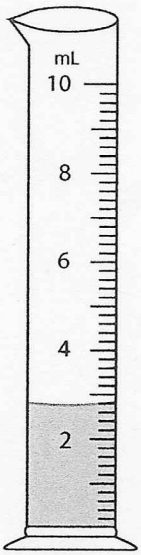

_____mL

4) 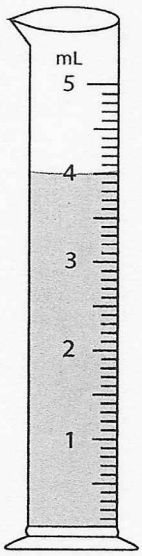

_____mL

5) 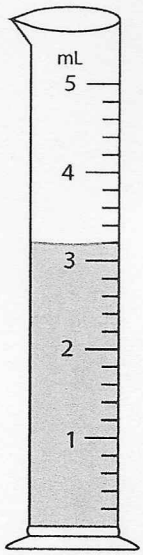

_____mL

6) 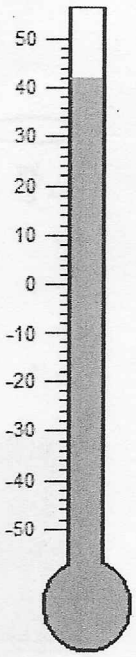

_____ °C

7) 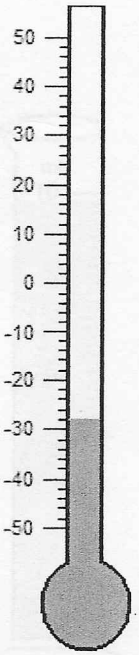

_____ °C

8) 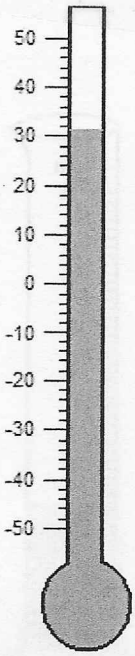

_____ °C

9) 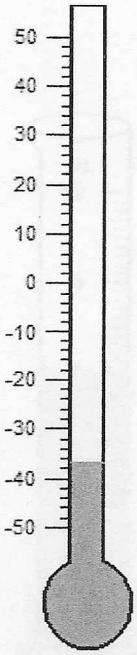

_____ °C

10) 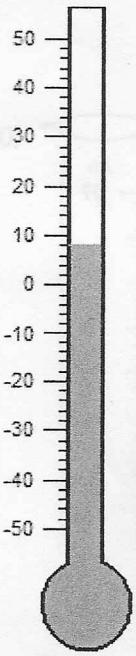

_____ °C